Cuenta las unidades sueltas y rodea en decenas. Mira debajo, ya están hechos. Luego, colorea la casilla que contiene el número de palillos que hay:

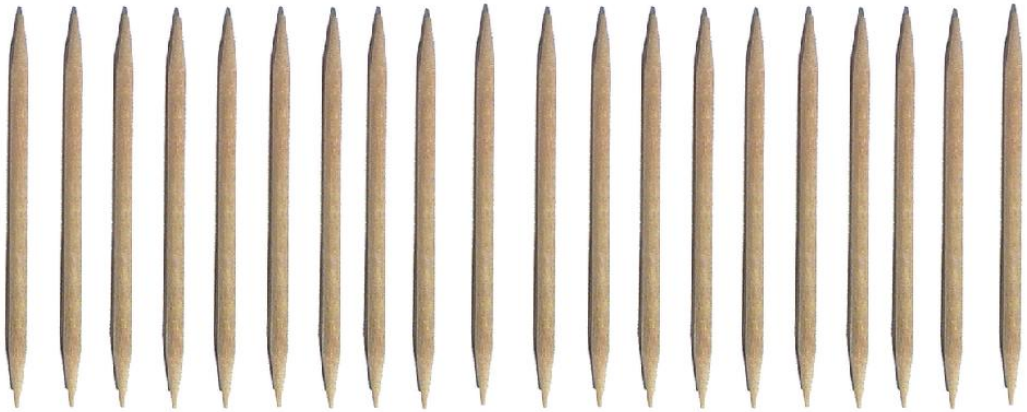

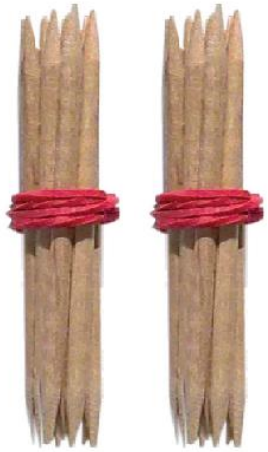

10	20	21	2

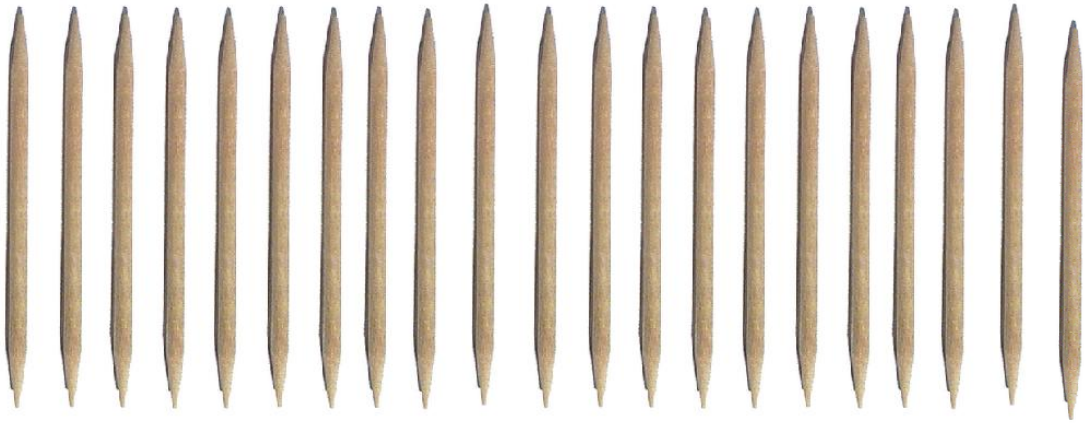

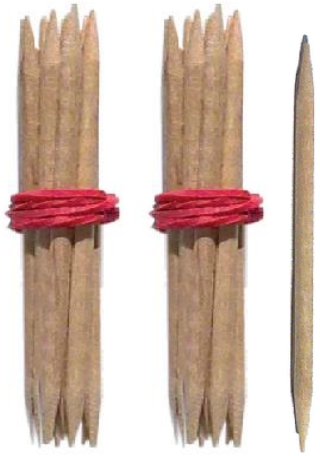

11	20	12	21

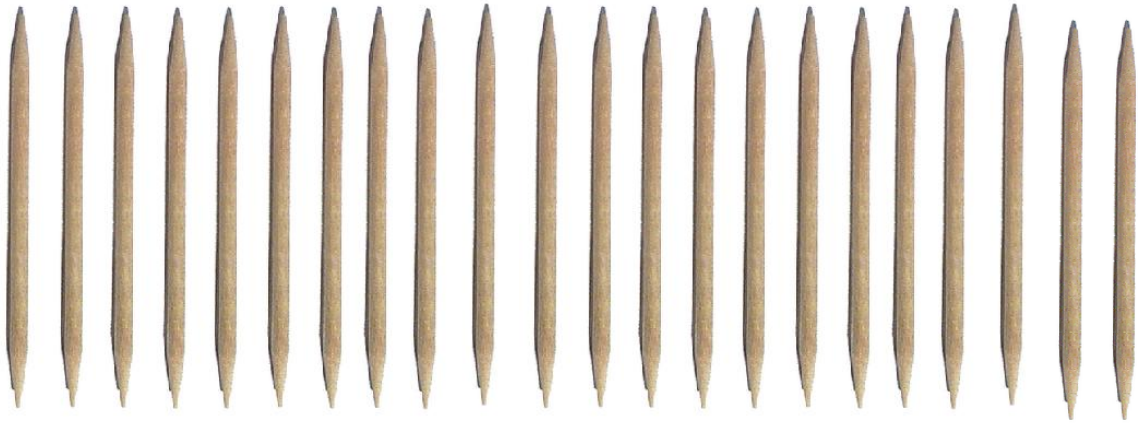

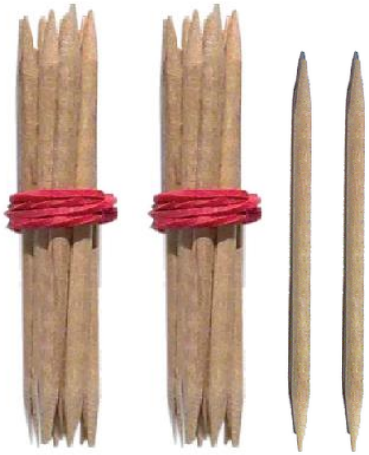

10	22	12	20

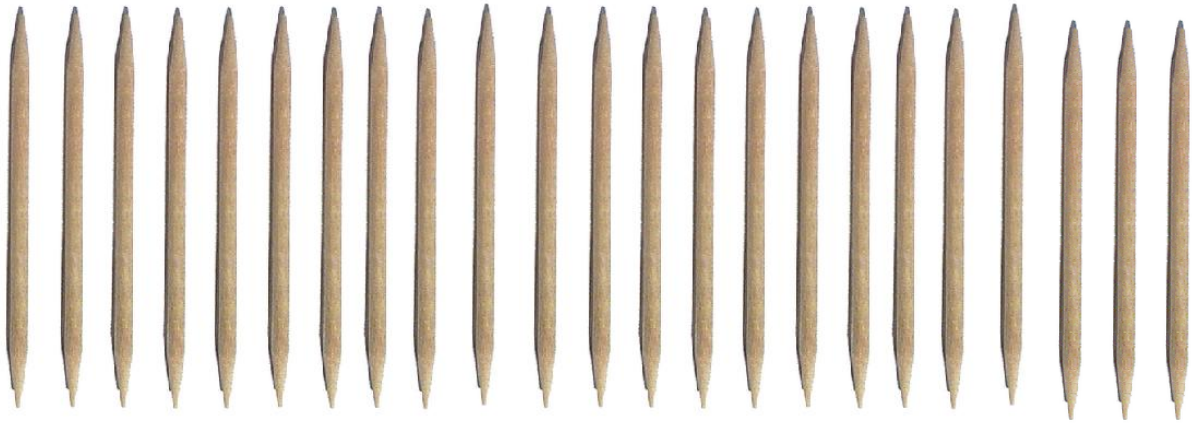

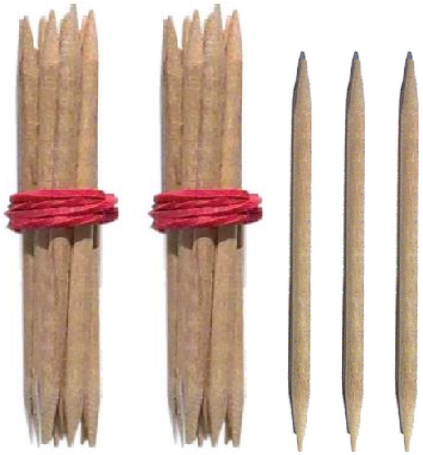

23	22	10	20

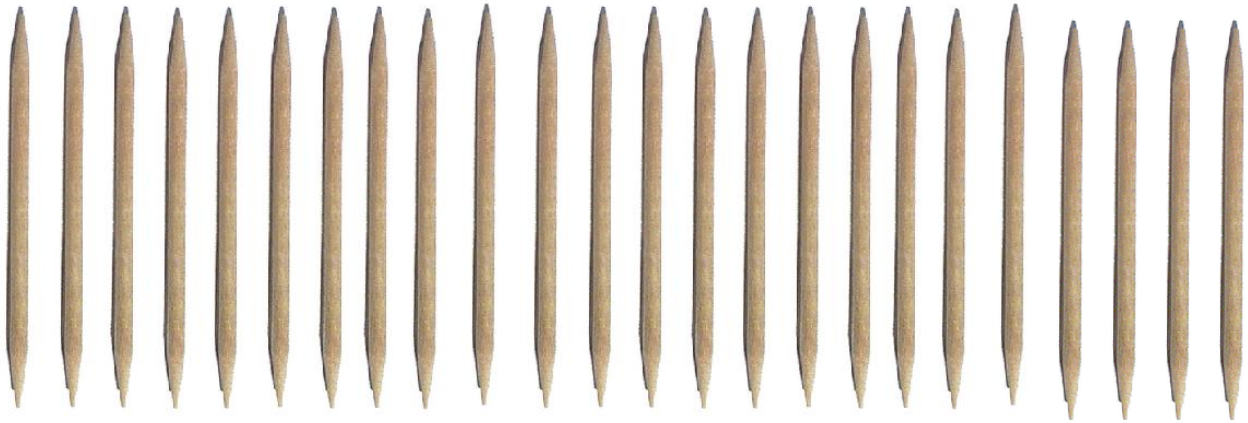

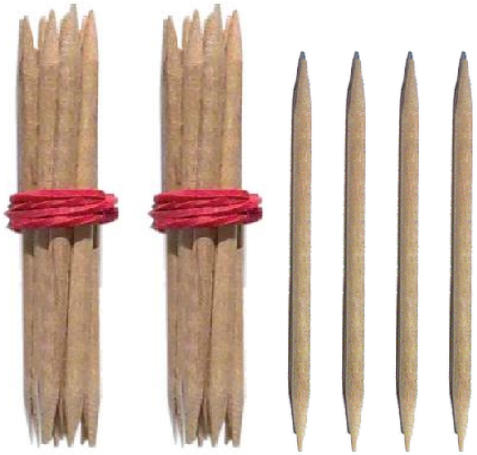

23	24	22	20

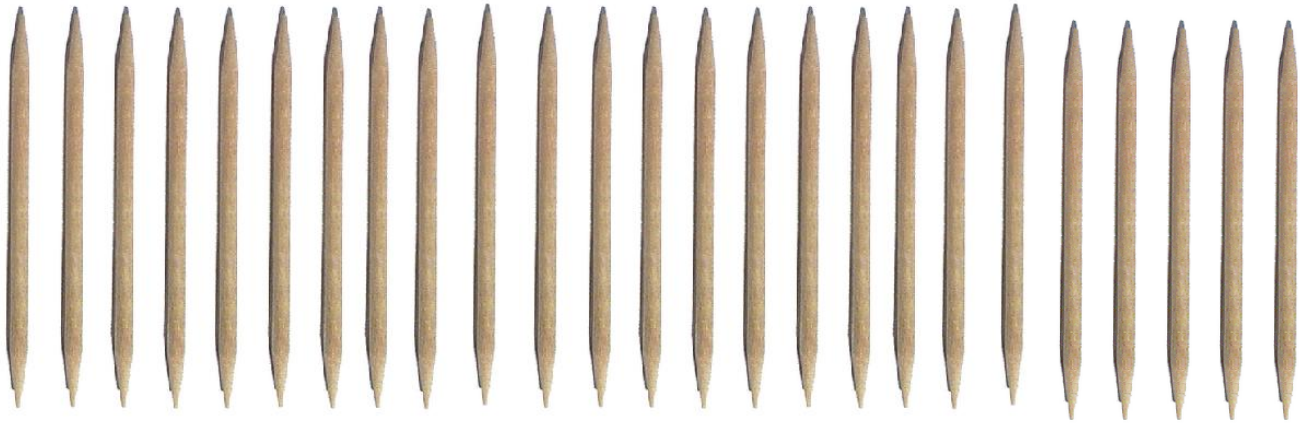

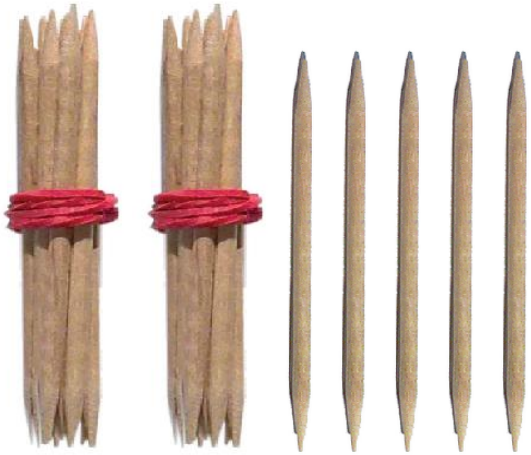

20	24	22	25

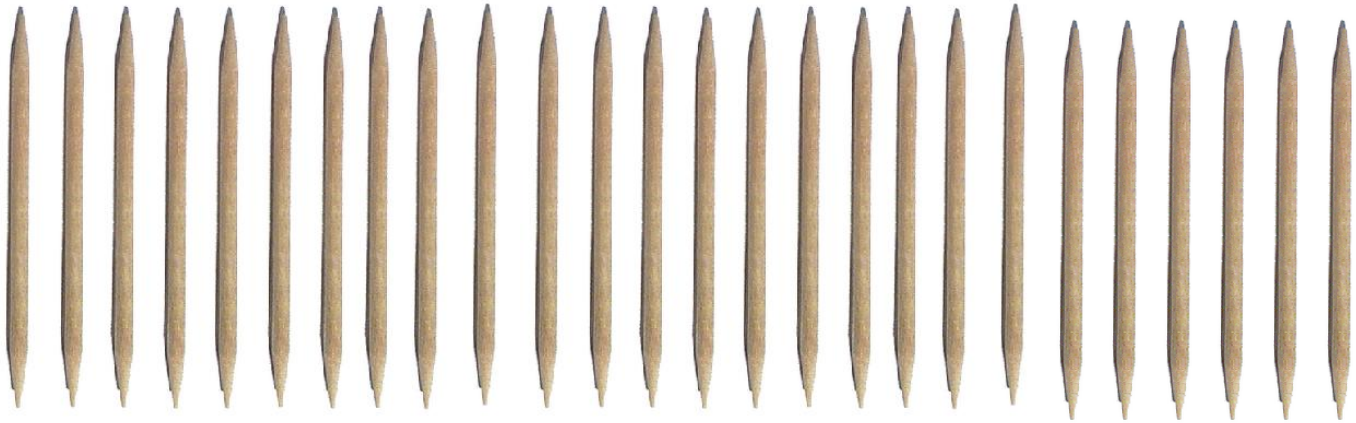

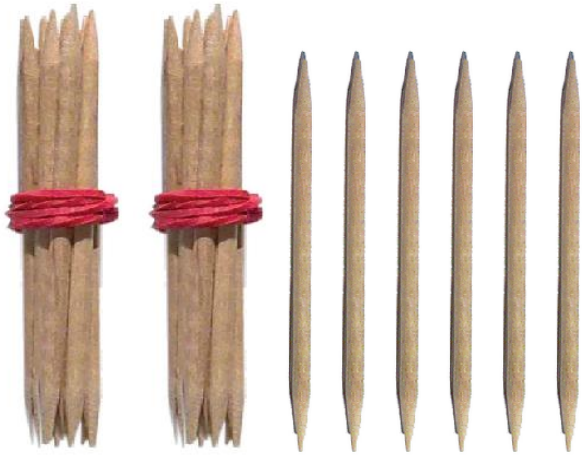

20	24	26	25

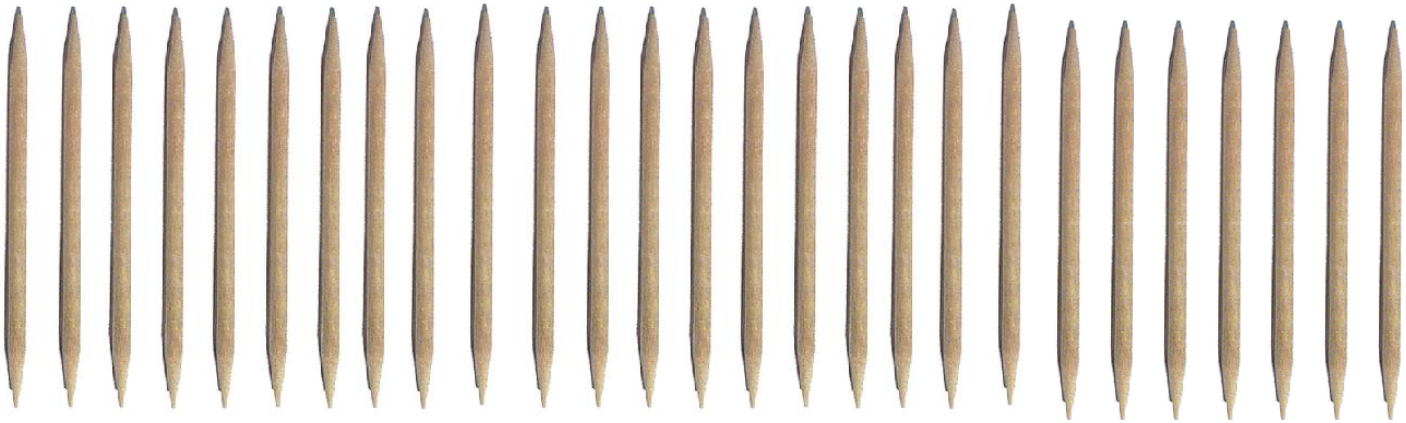

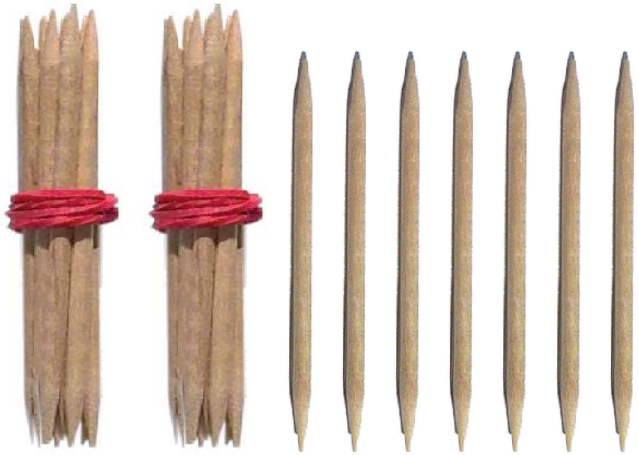

27	24	26	25

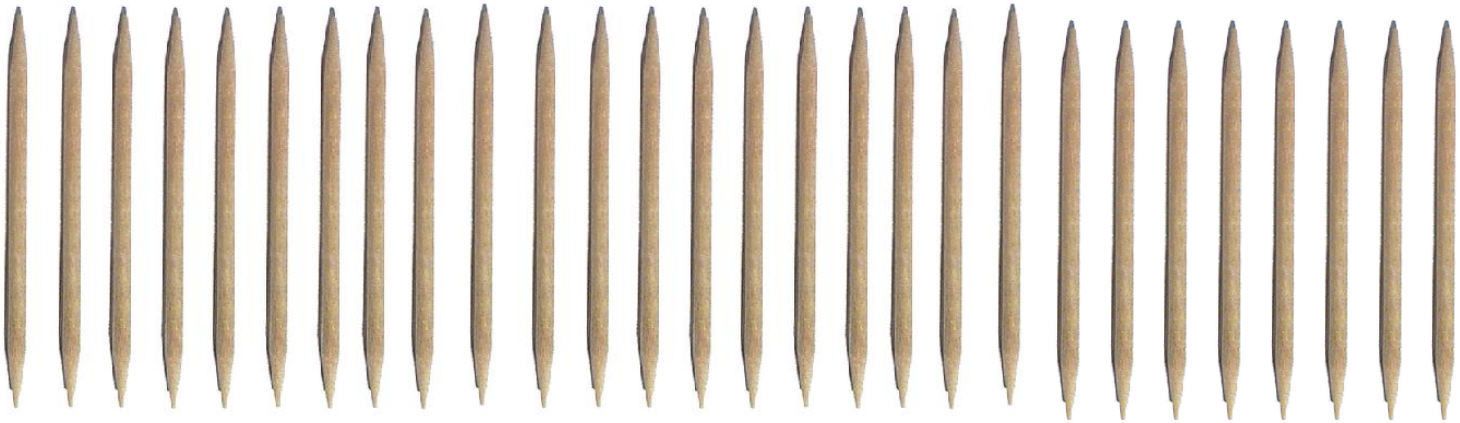

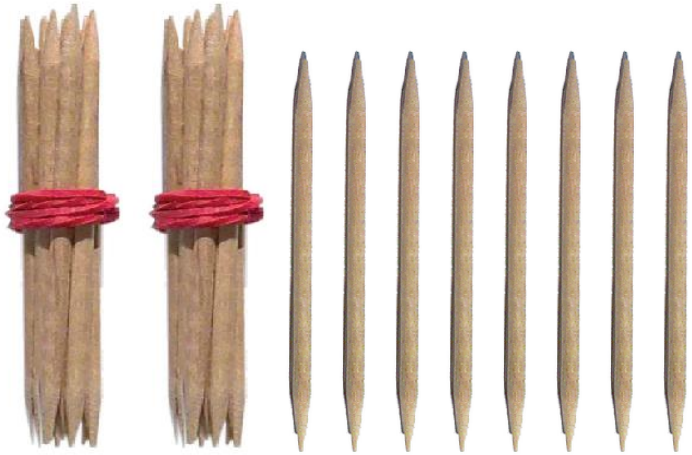

27	24	26	28

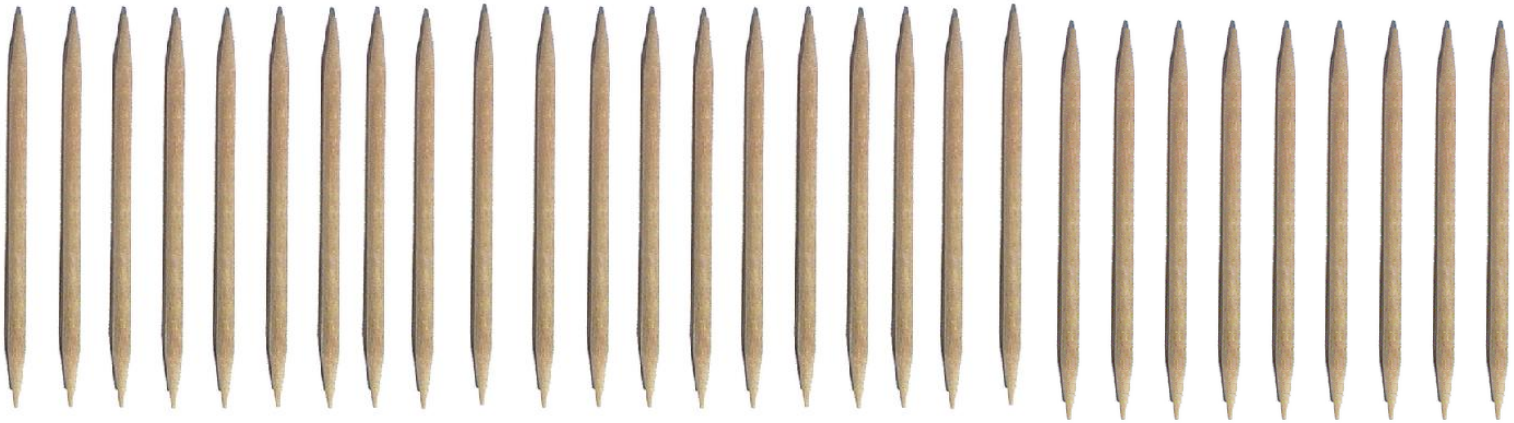

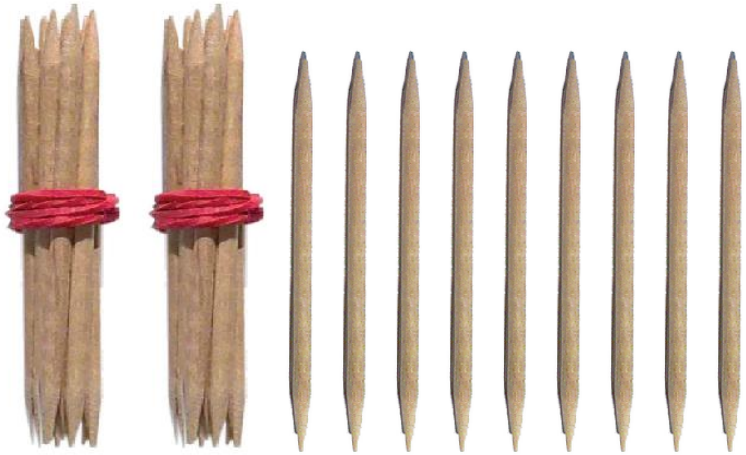

27	24	29	28

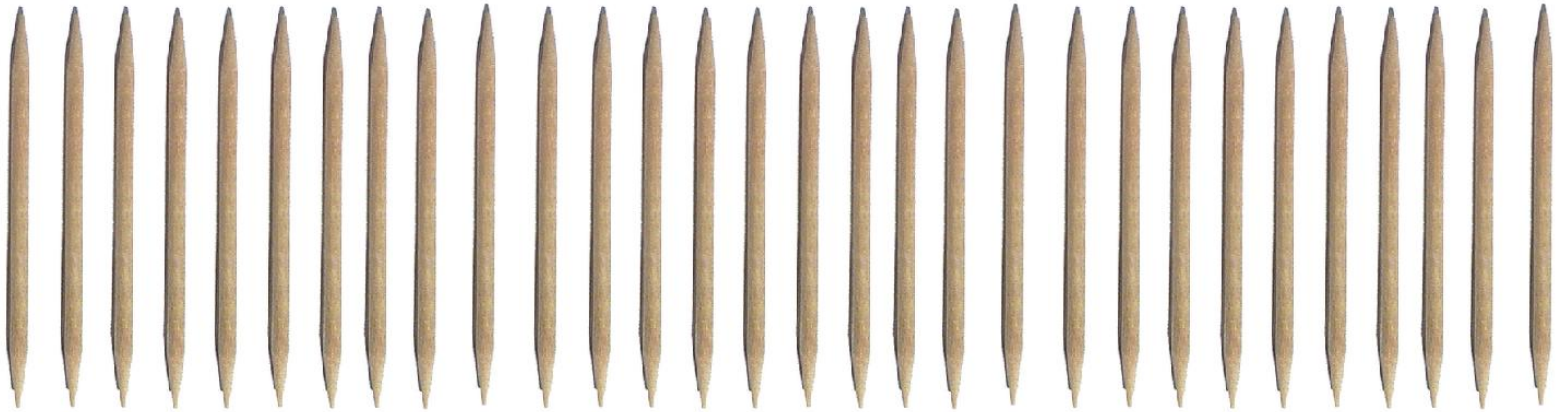

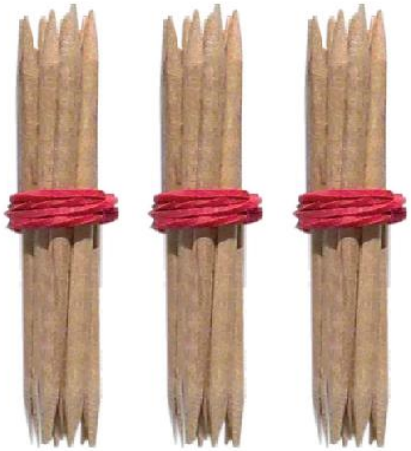

20	30	29	28