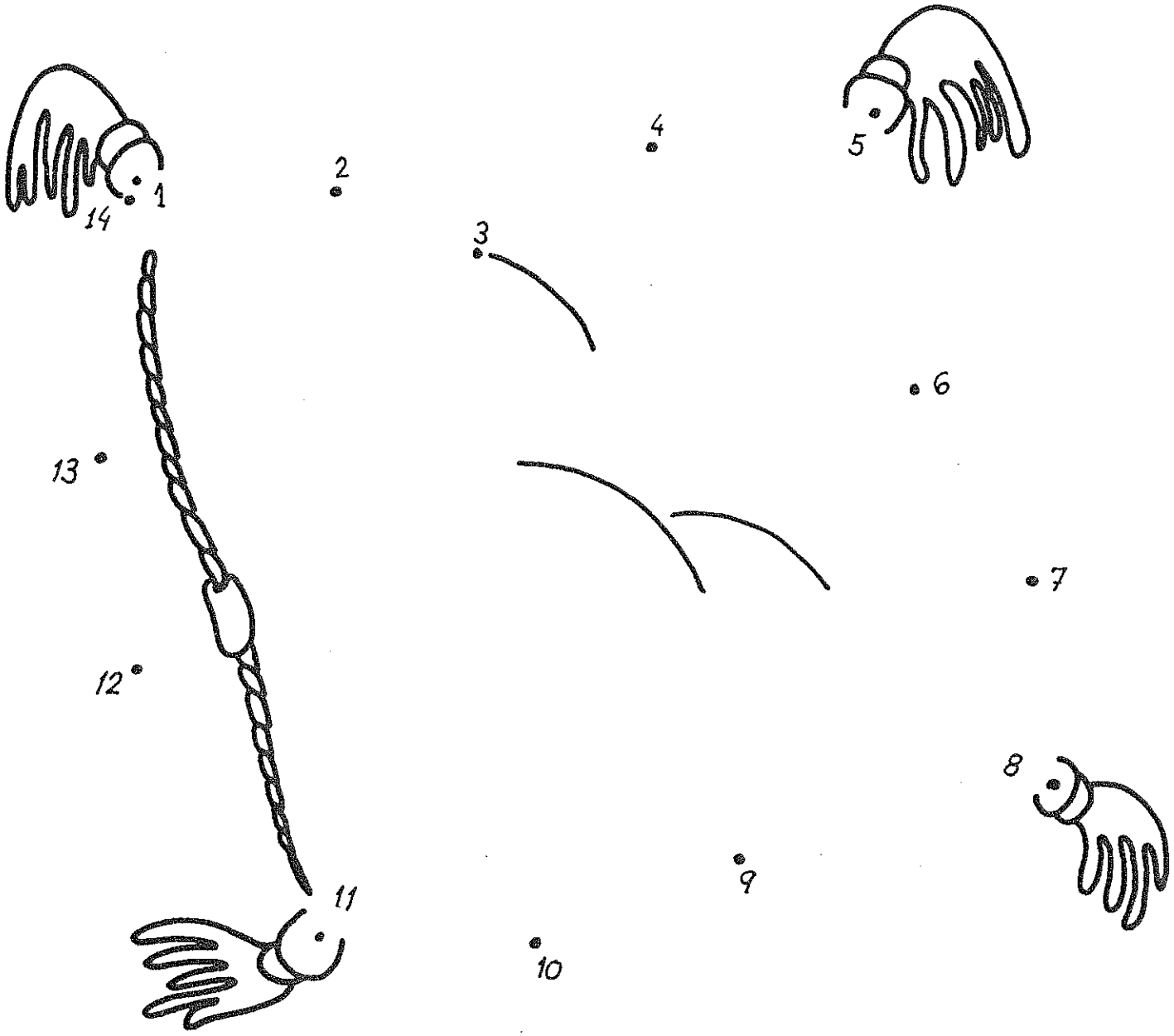

Une los puntos siguiendo la numeración. Colorea

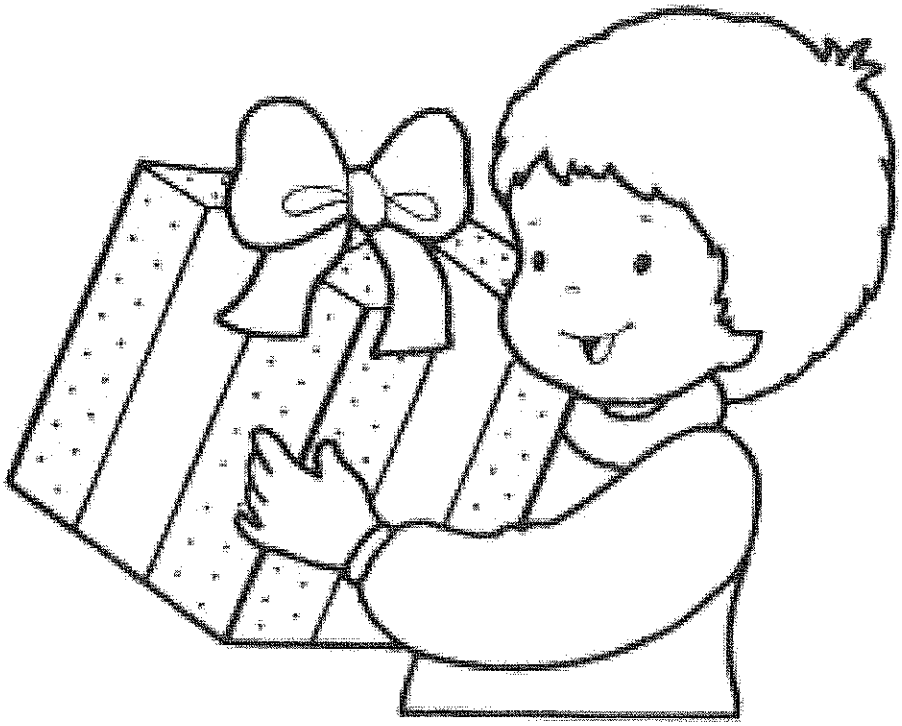

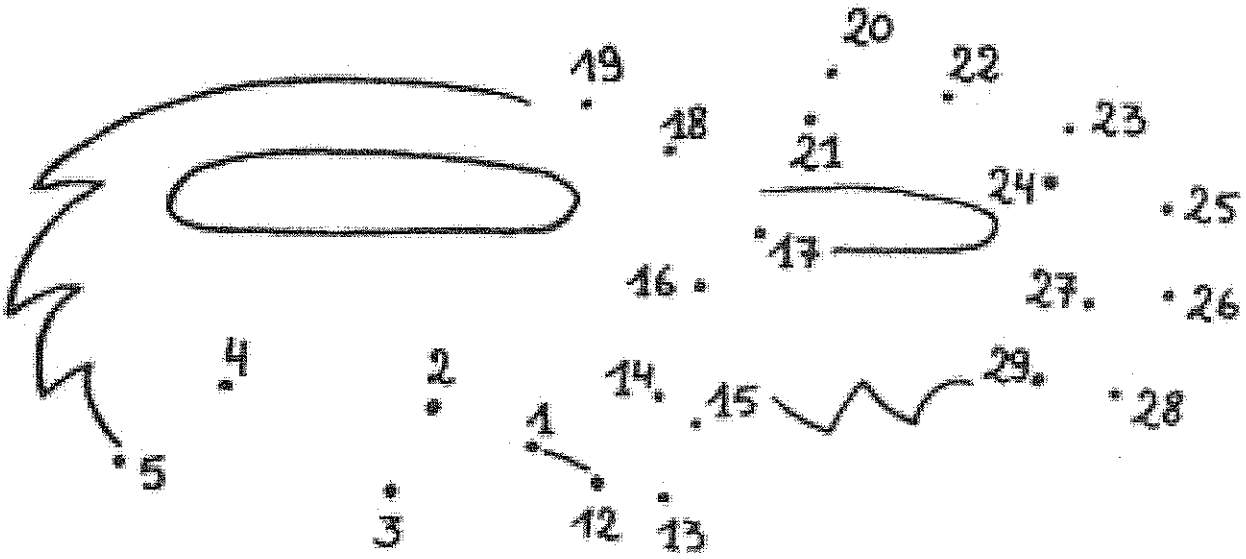

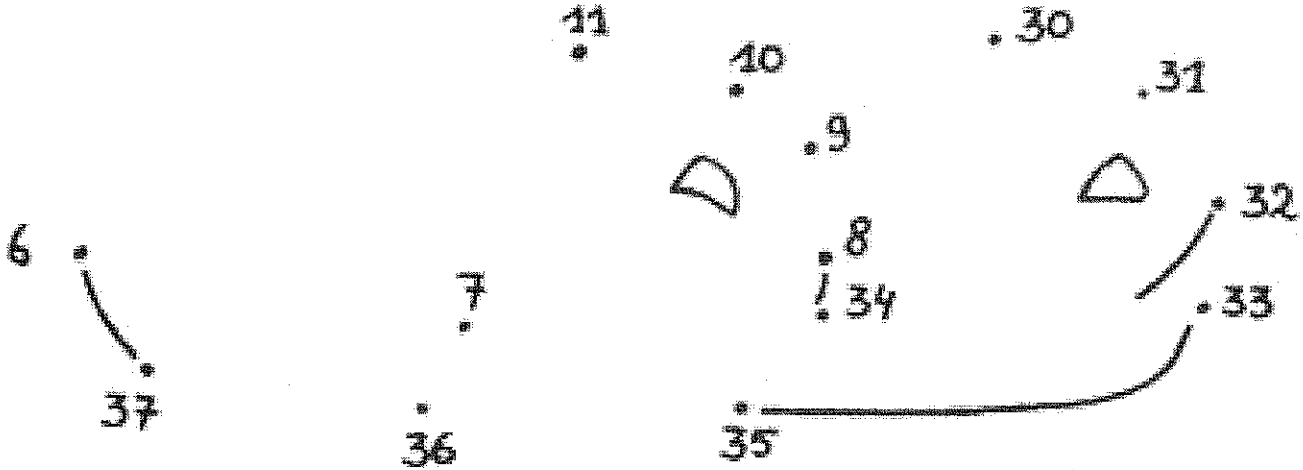

http://www.coloriez.com

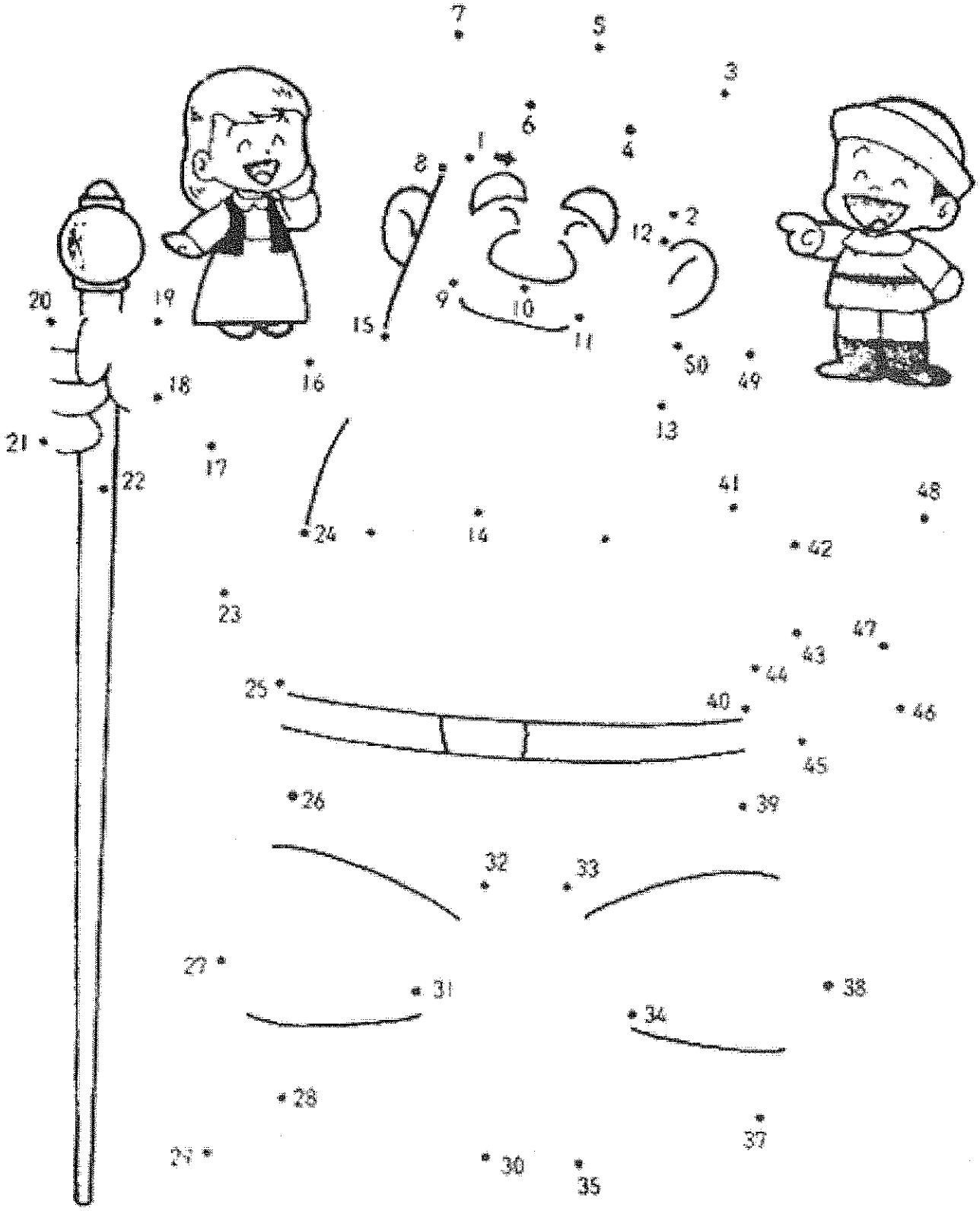

WWW.PARAPINTARYOOLOREAR.COM

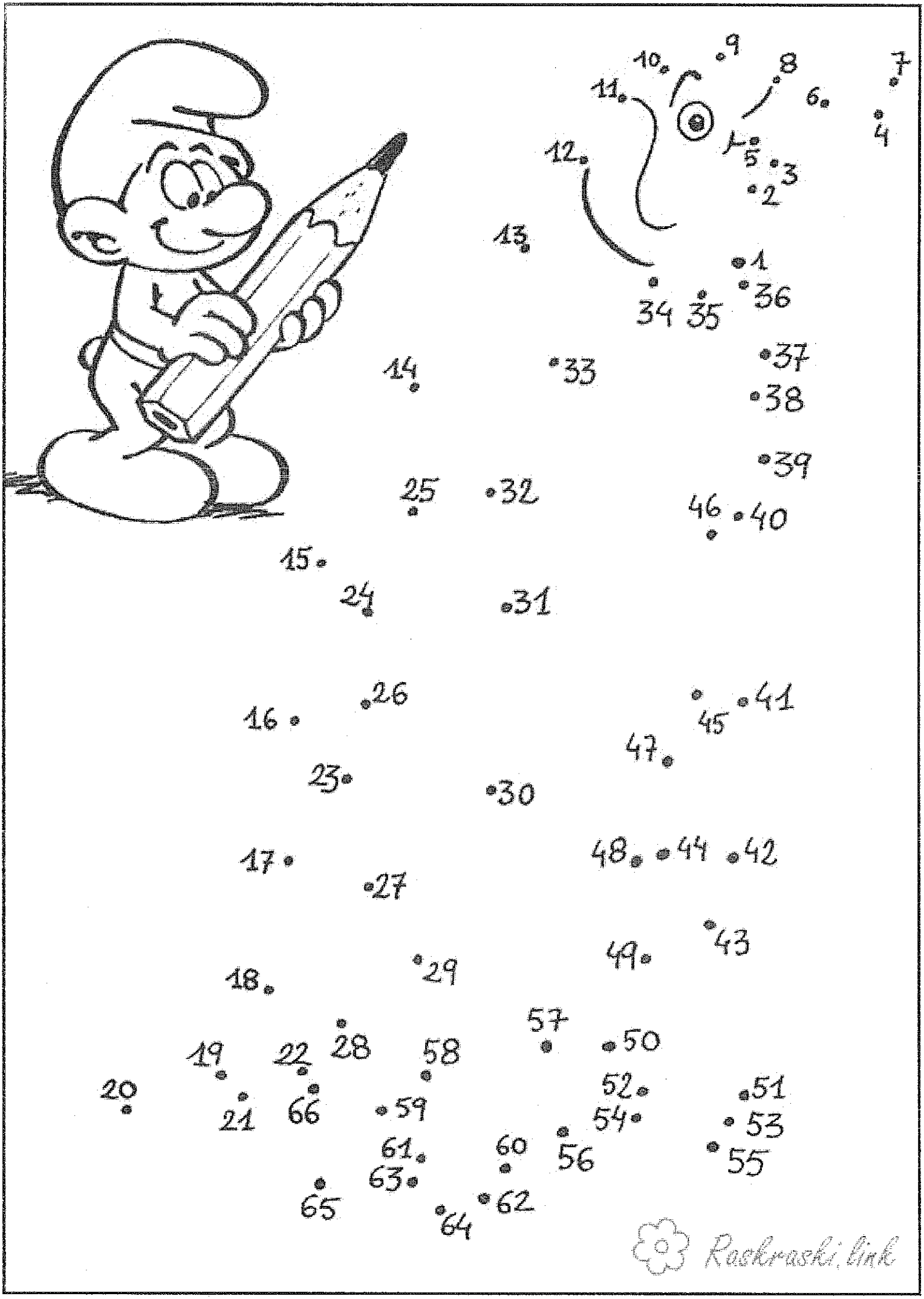
Raskraski.link

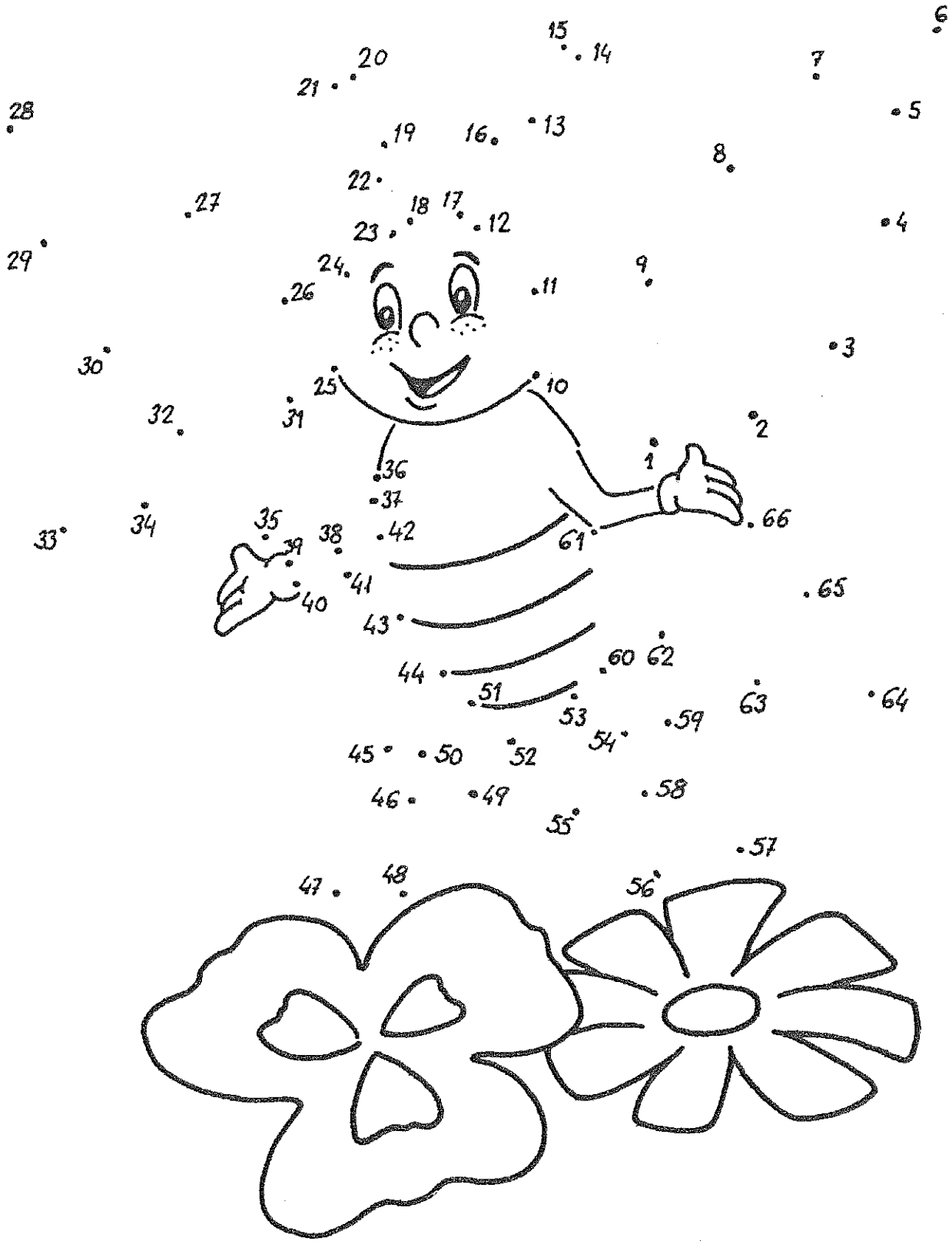

Une los puntos siguiendo la numeración. Colorea.

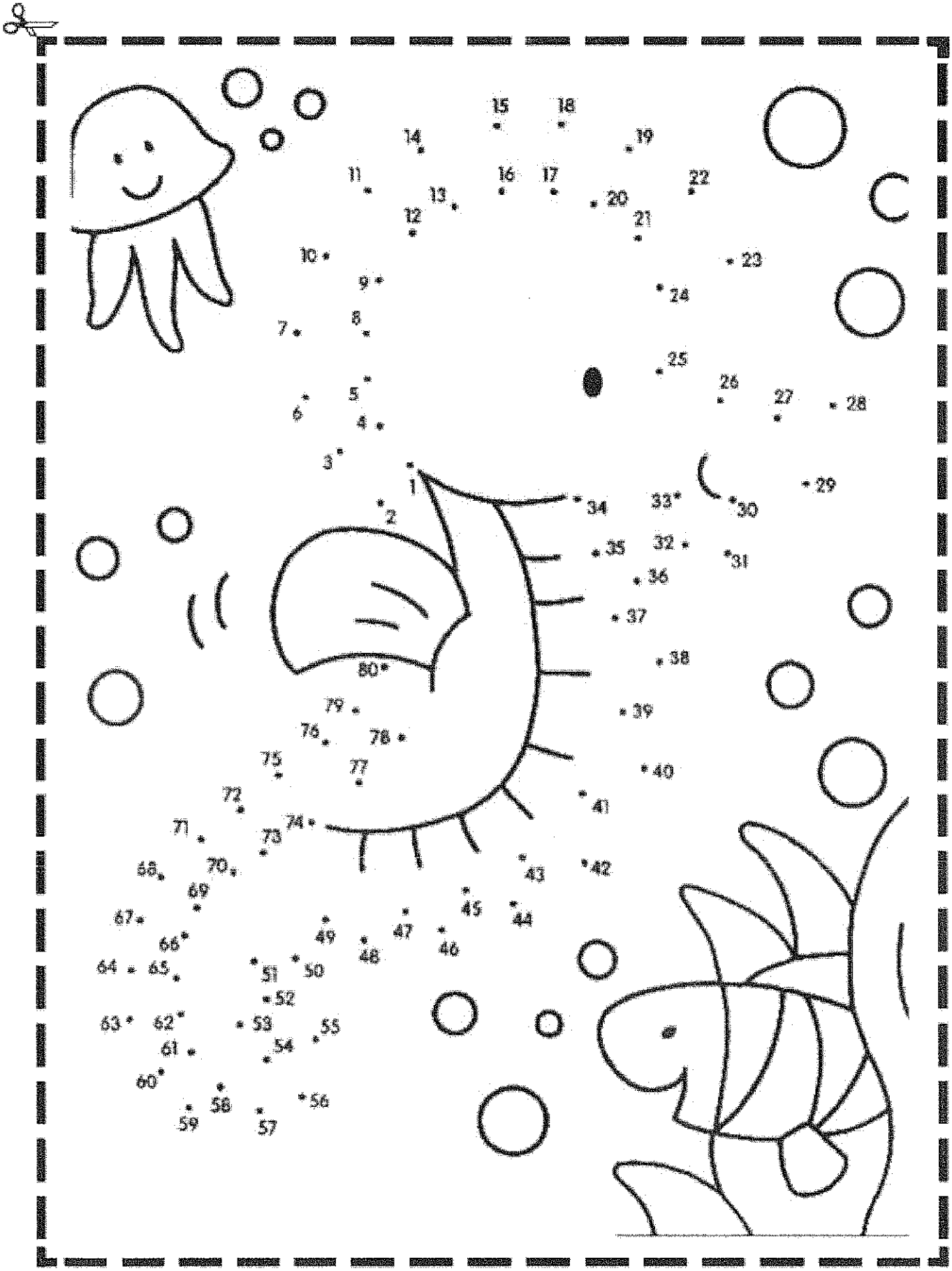
15 18 19 14 11 16 17 22 13 20 12 21 10 23 9 24 8 7 25 5 26 27 28 6 4 3 1 29 2 34 33 30 35 32 31 36 37 38 80 39 79 76 78 75 77 40 72 41 71 74 73 70 68 43 42 69 67 45 44 49 47 66 48 46 64 65 51 50 52 63 62 53 55 61 54 60 58 56 59 57

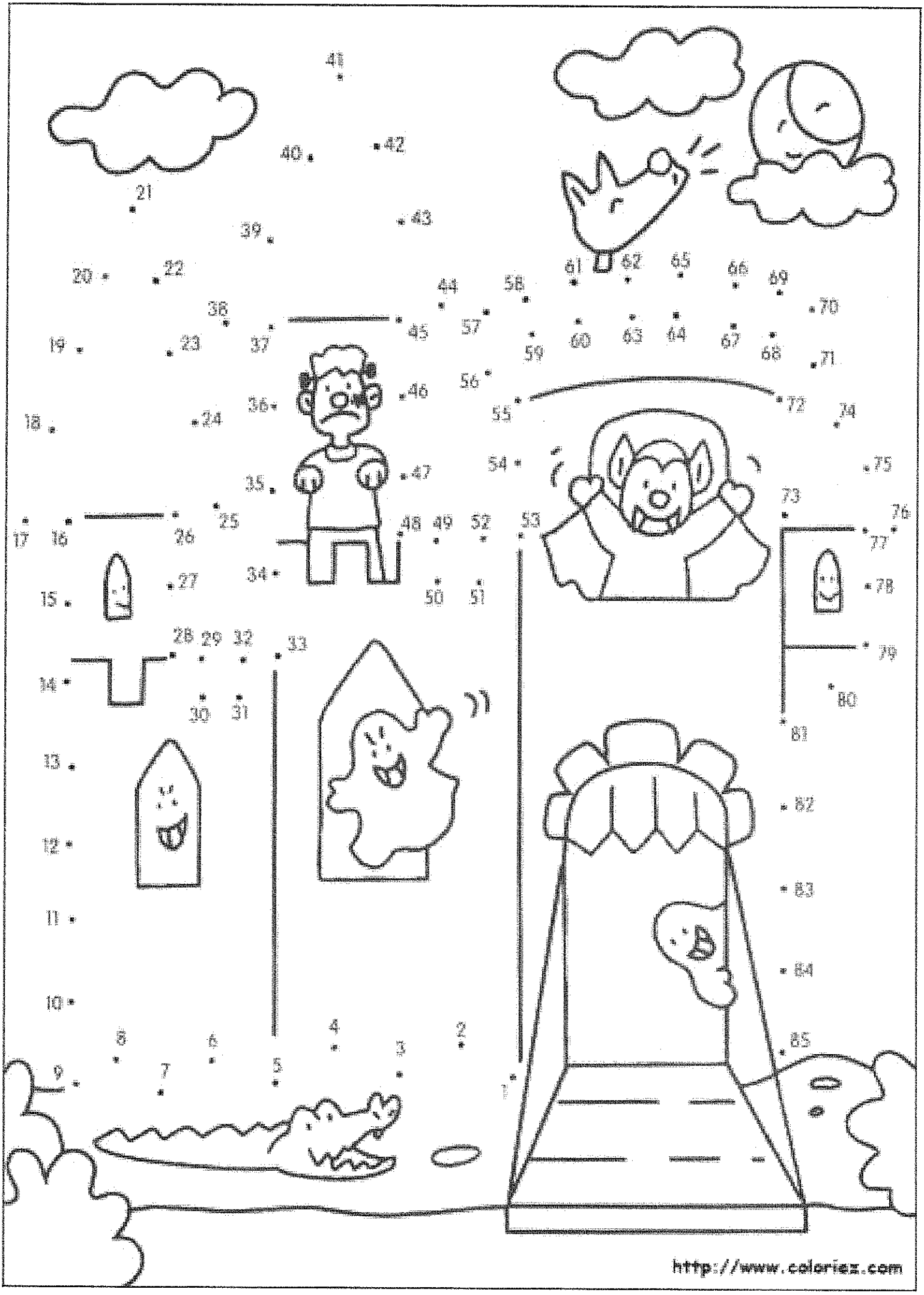
http://www.coloriez.com

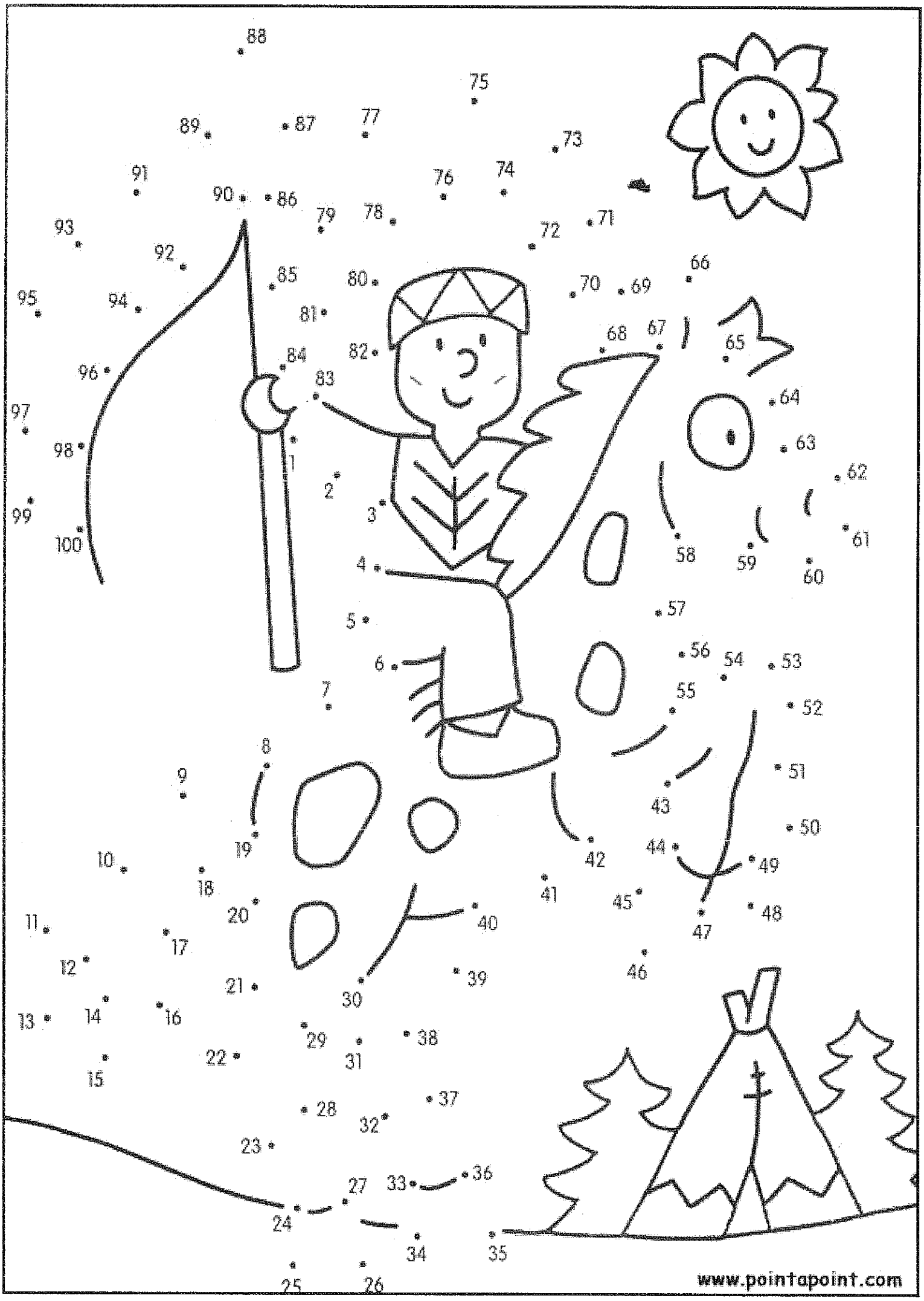
www.pointapoint.com

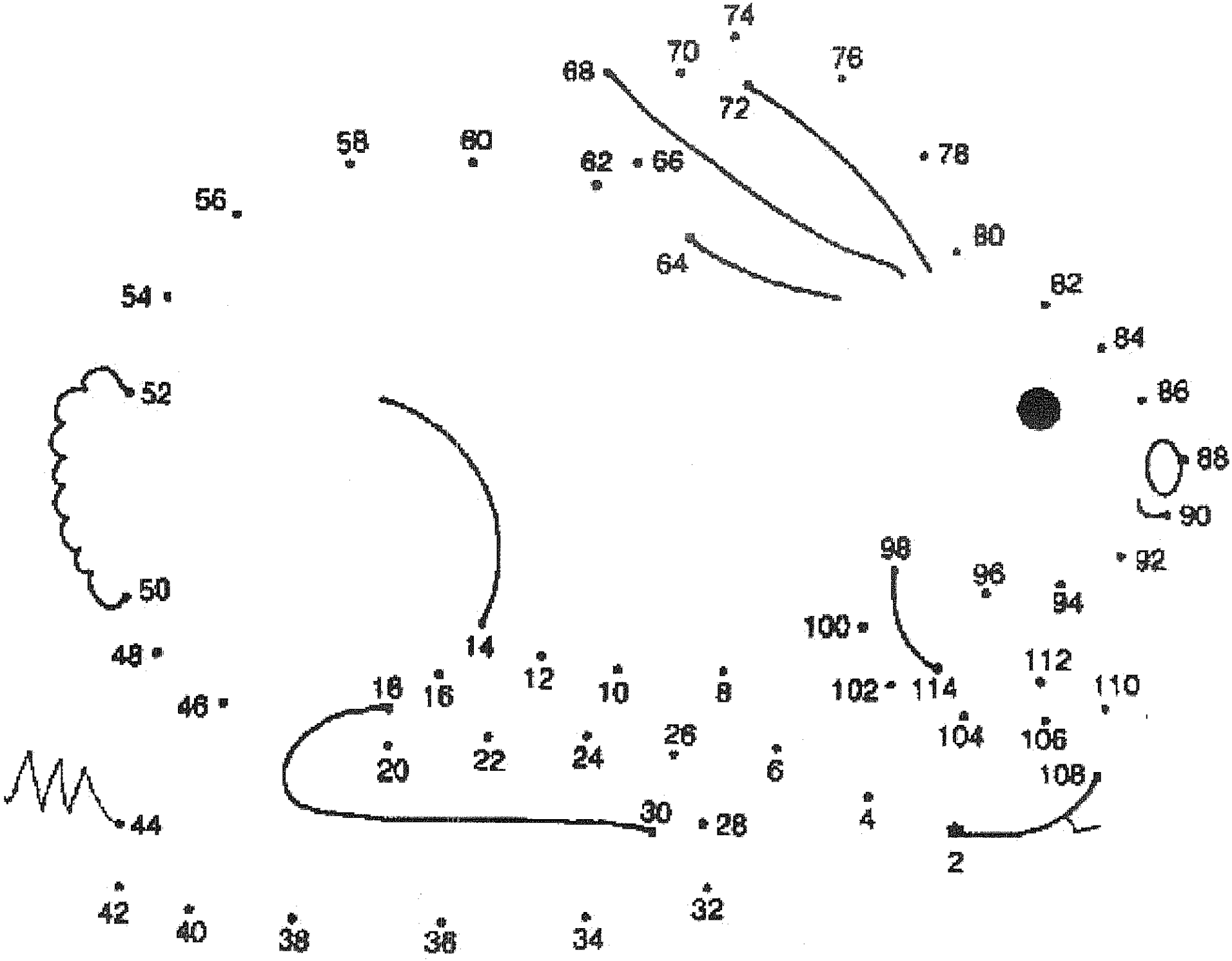
74
70
76
68
72
58
60
62
66
78
56
80
64
54
82
84
52
86
88
90
98
92
96
94
50
100
14
48
12
112
18
16
10
8
102
114
110
46
104
106
26
20
22
24
6
108
44
30
28
4
2
42
32
40
38
36
34

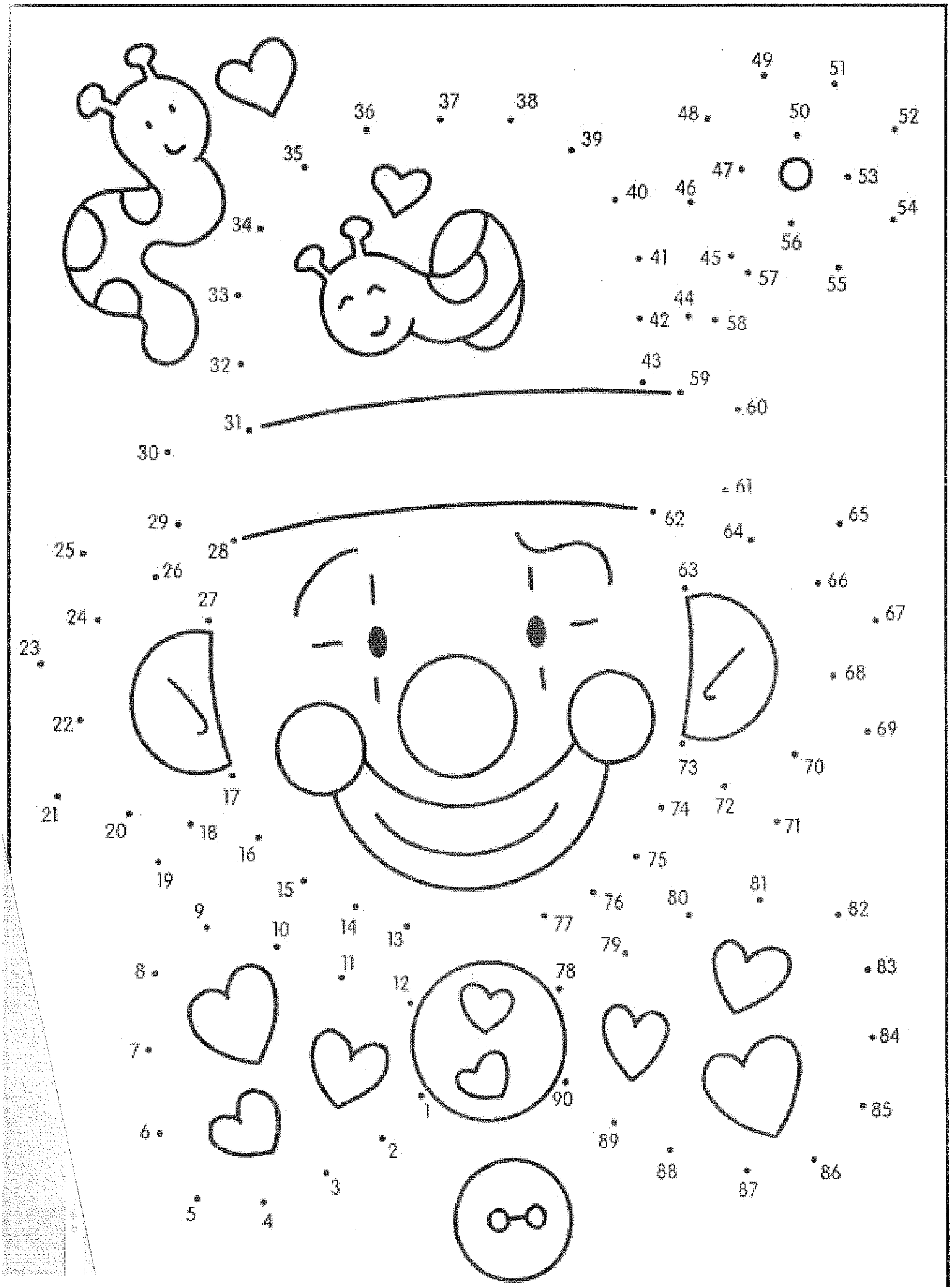

www.pointapoint.com

Encuentra las 5 diferencias

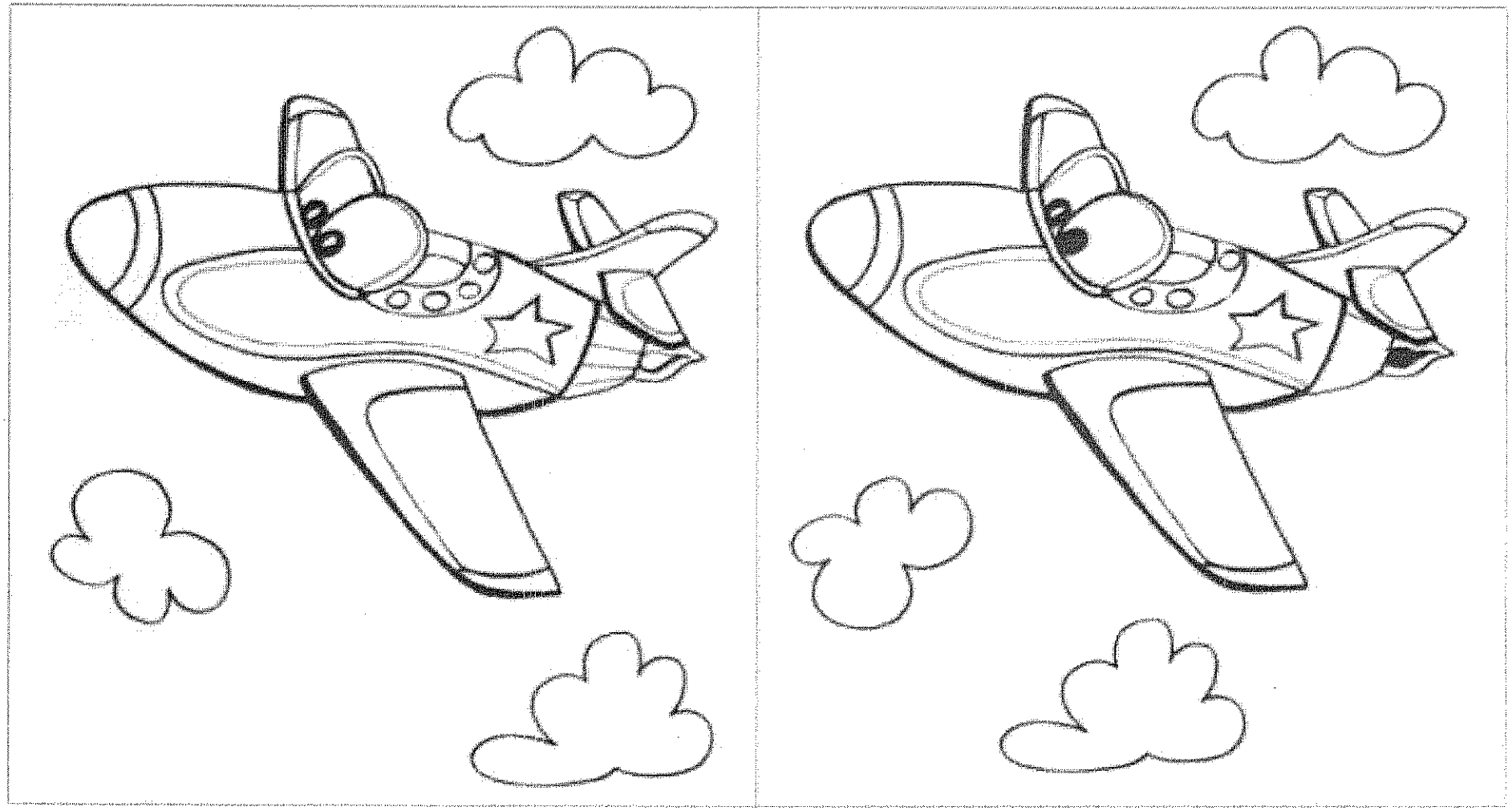