Completa los números que faltan en cada figura

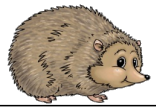

	14	
43		45
	54	55
	64	
	94	

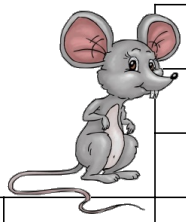

		16	
		46	
	55	56	57
	65		
		96	

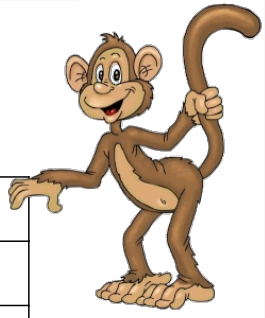

11	12	
21		
31		
51		
61		
71		

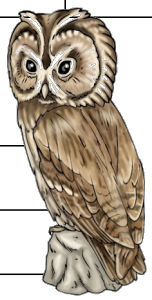

	33	
		84

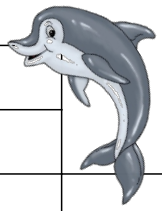

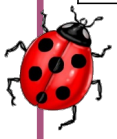

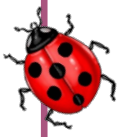

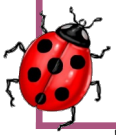

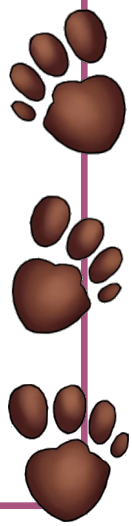

	39	
	59	
78	79	80
88		
98		